2씩 몇 번 뺄 수 있나요?

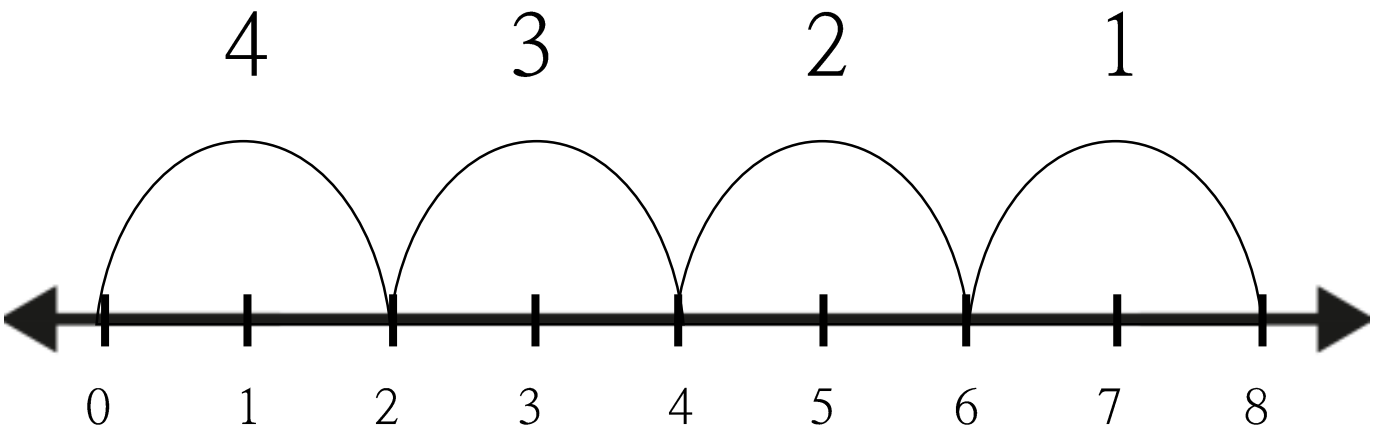

$$8 \div 2 =$$

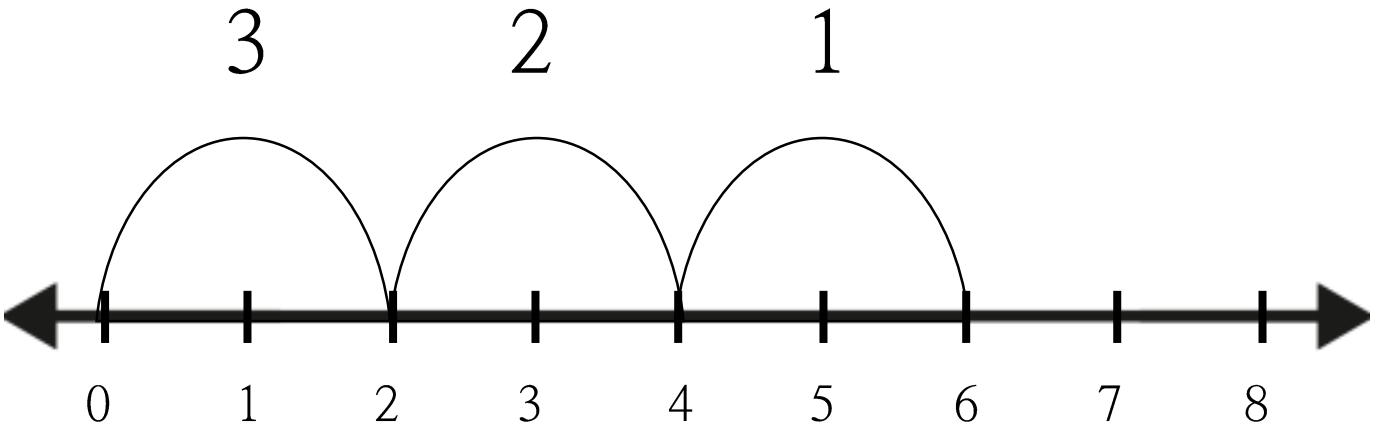

$$6 \div 2 =$$

2씩 몇 번 뺄 수 있나요?

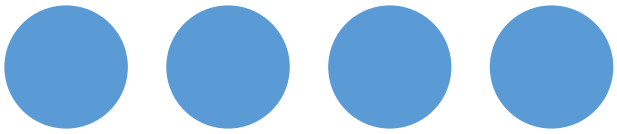

$4 \div 2 =$

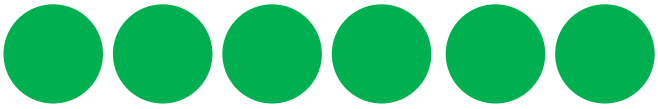

$6 \div 2 =$

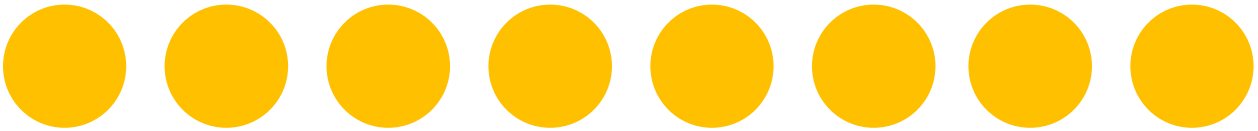

$8 \div 2 =$

4씩 몇 번 뺄 수 있나요?

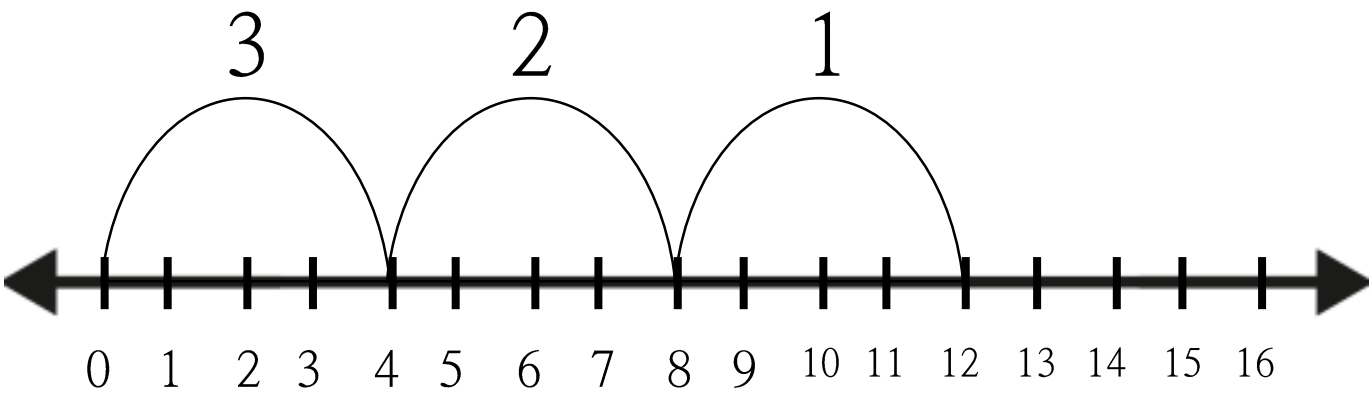

$$12 \div 4 =$$

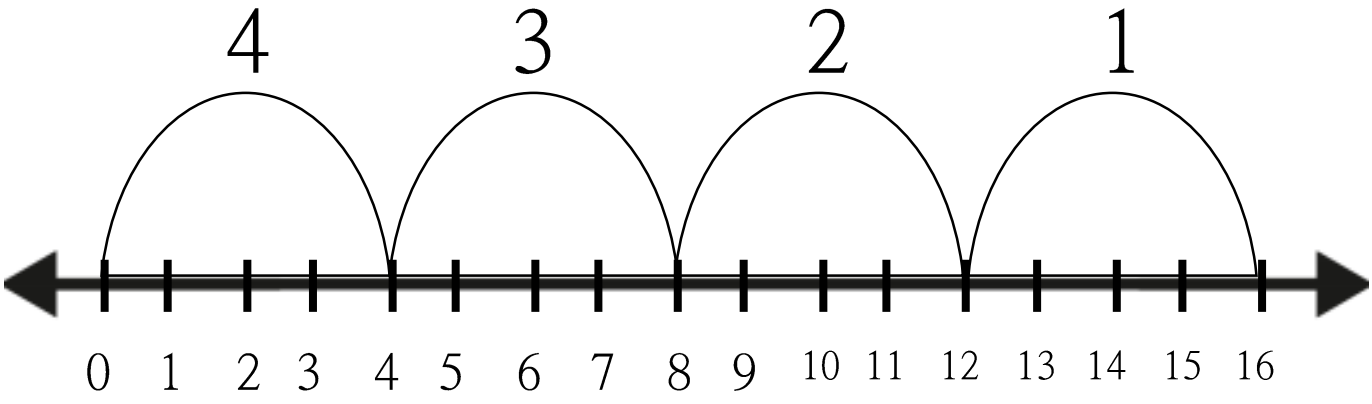

$$16 \div 4 =$$

2단계

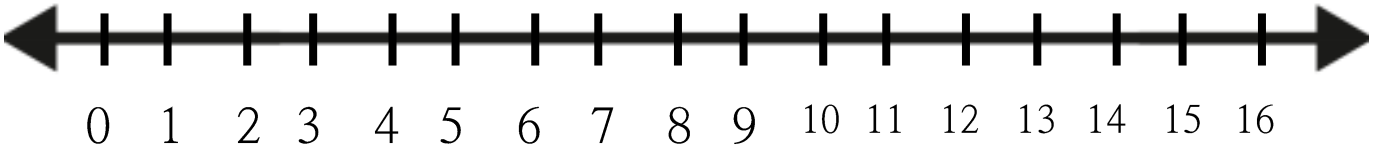

$$12 \div 3 =$$

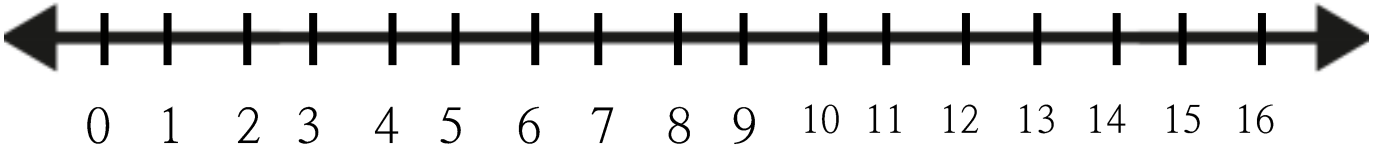

$$10 \div 2 =$$

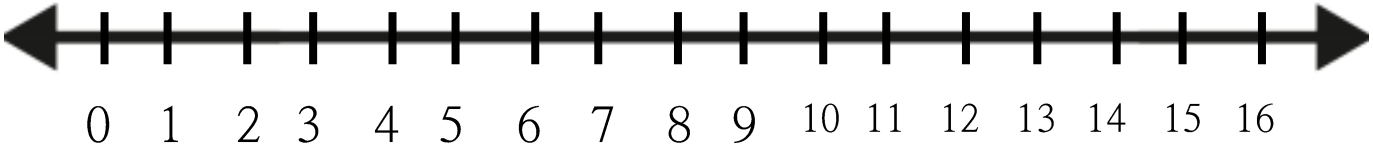

$$10 \div 5 =$$

2단계

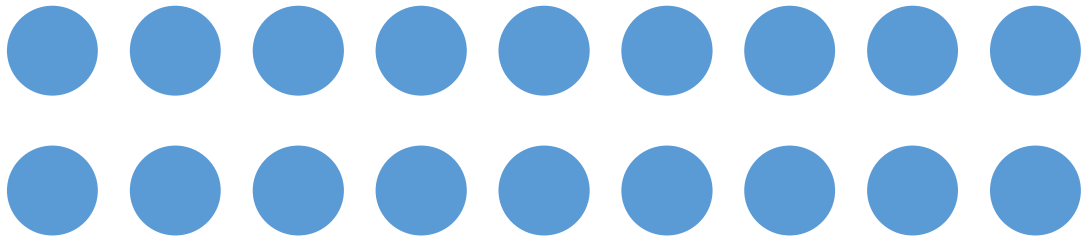

$18 \div 6 =$

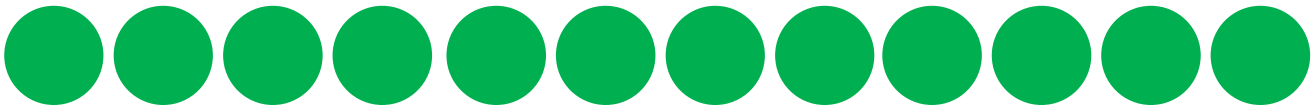

$12 \div 3 =$

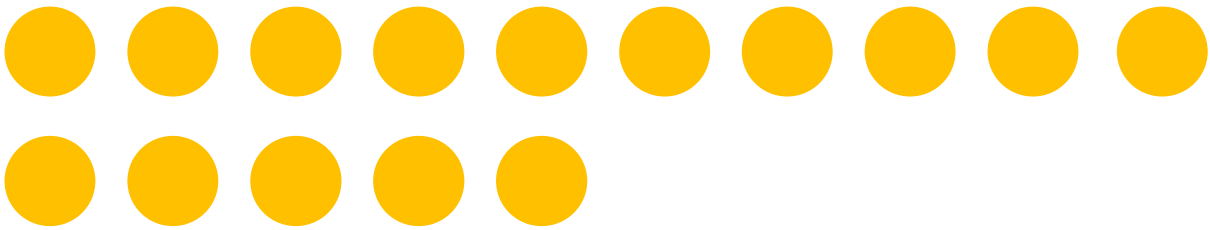

$15 \div 5 =$

3단계

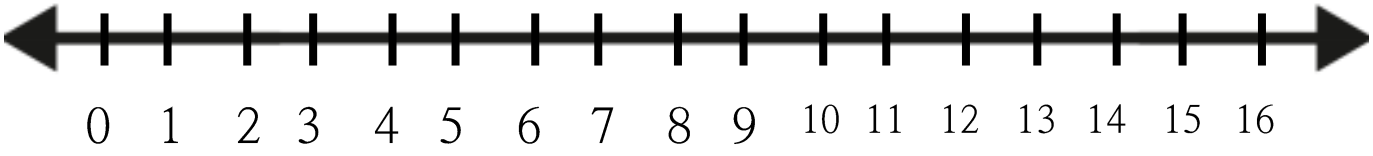

$$15 \div 3 =$$

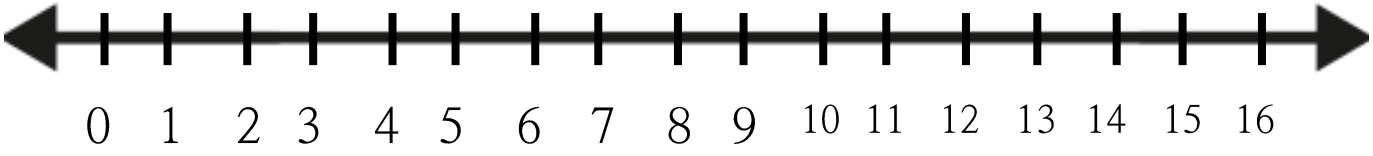

$$15 \div 5 =$$

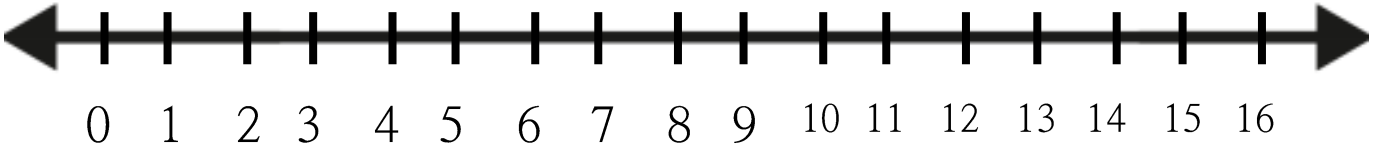

$$12 \div 6 =$$

3단계

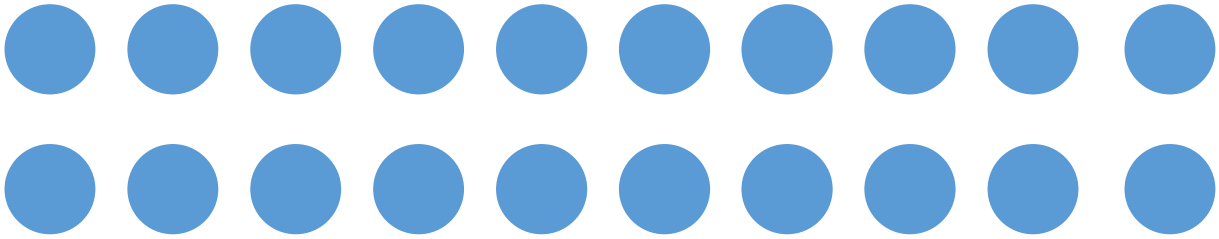

$20 \div 5 =$

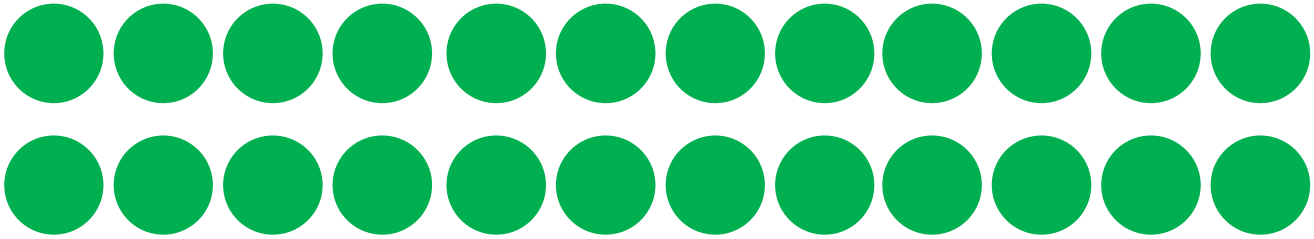

$24 \div 6 =$

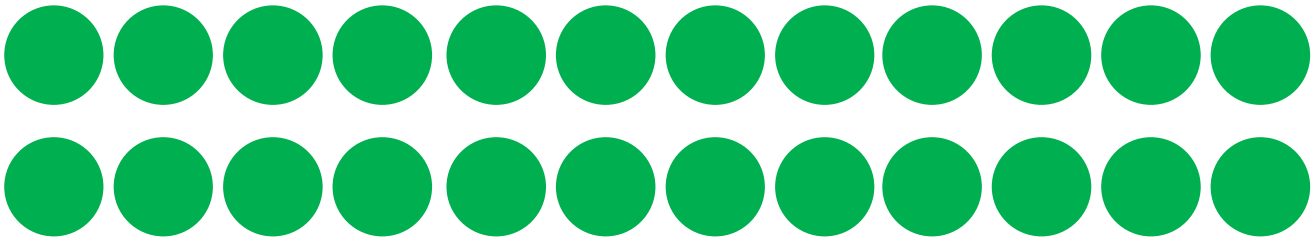

$24 \div 4 =$