10칸을 모두 채우려면 몇 개가 더 필요할까요?

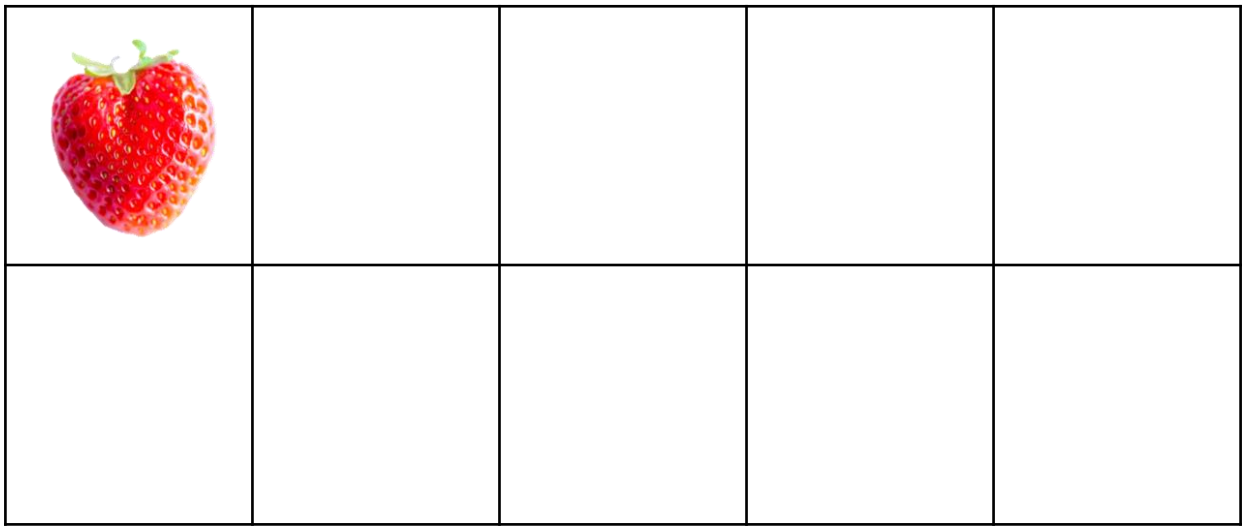

1 , ☐

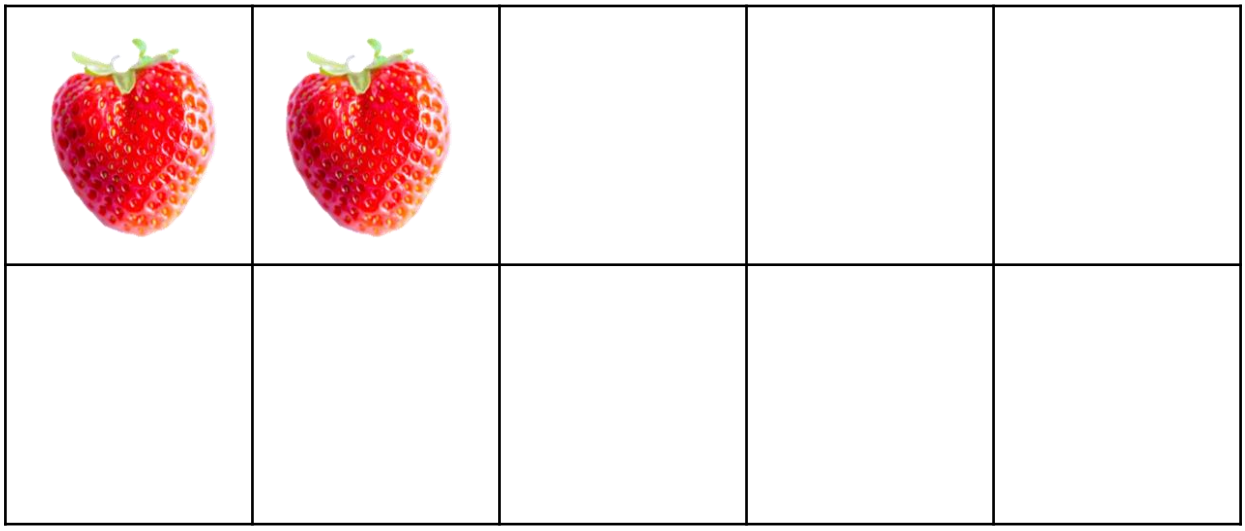

2 , ☐

10칸을 모두 채우려면 몇 개가 더 필요할까요?

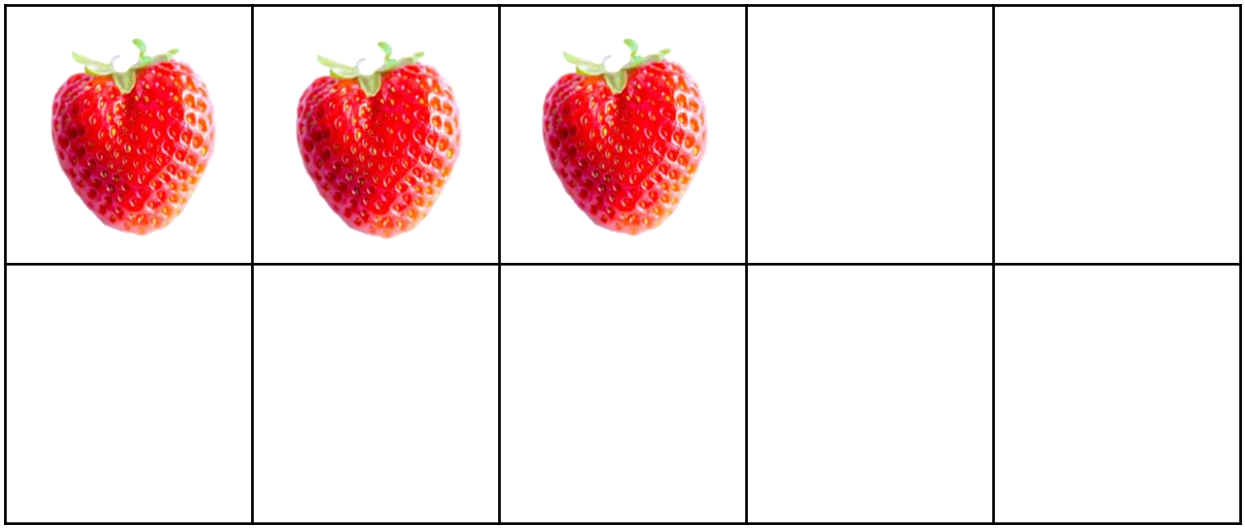

,

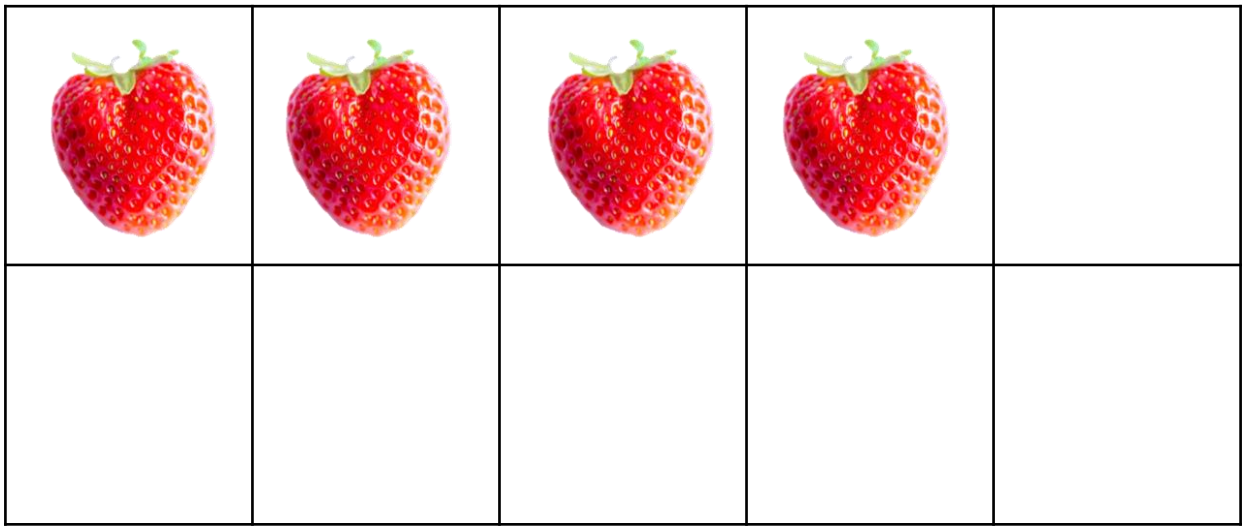

,

10칸을 모두 채우려면 몇 개가 더 필요할까요?

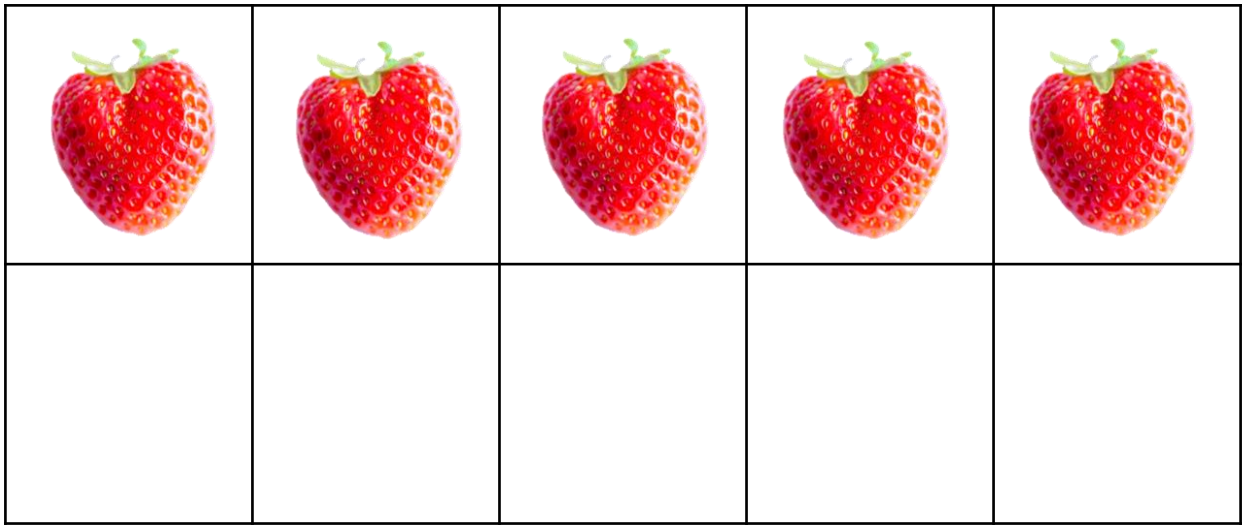

,

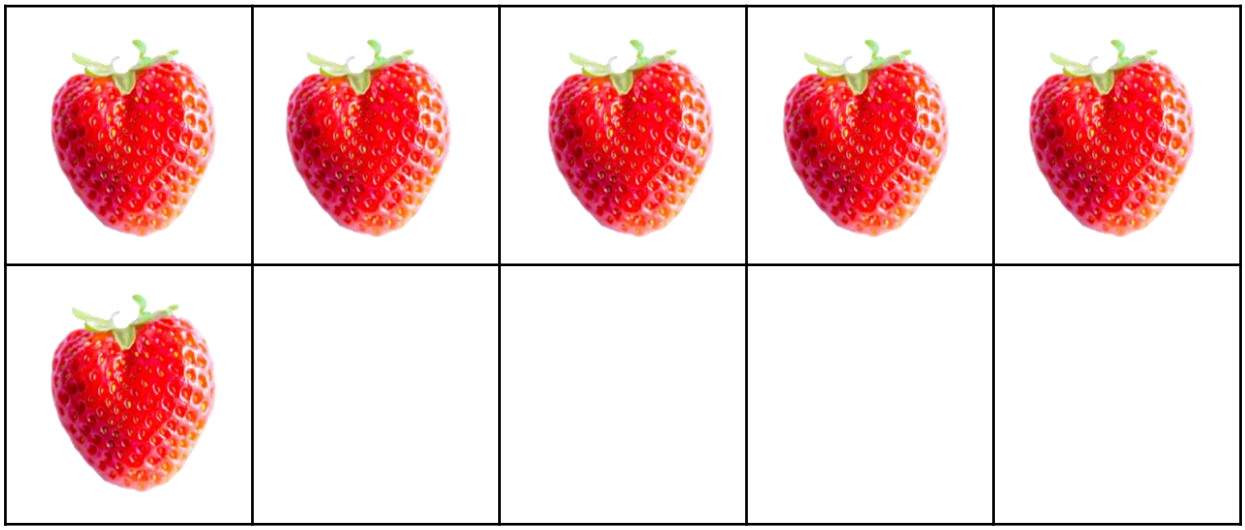

,

10칸을 모두 채우려면 몇 개가 더 필요할까요?

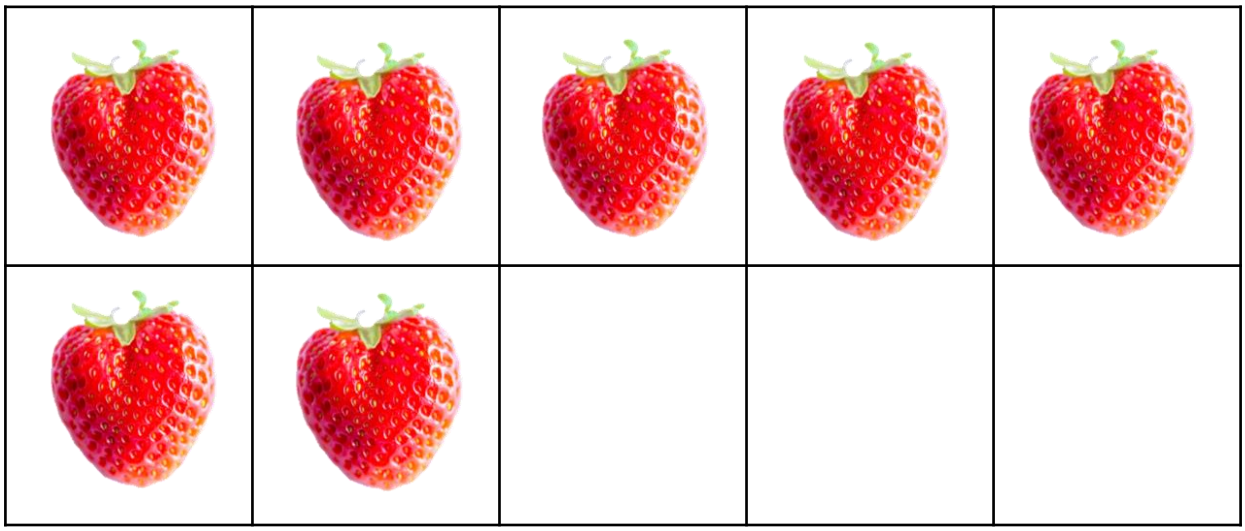

,

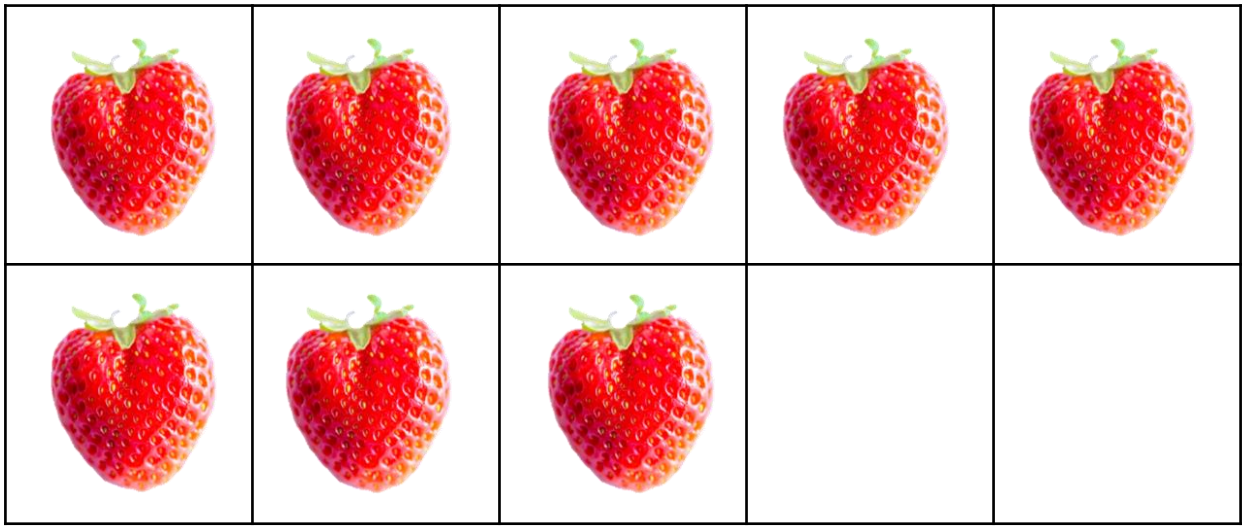

,

10칸을 모두 채우려면 몇 개가 더 필요할까요?

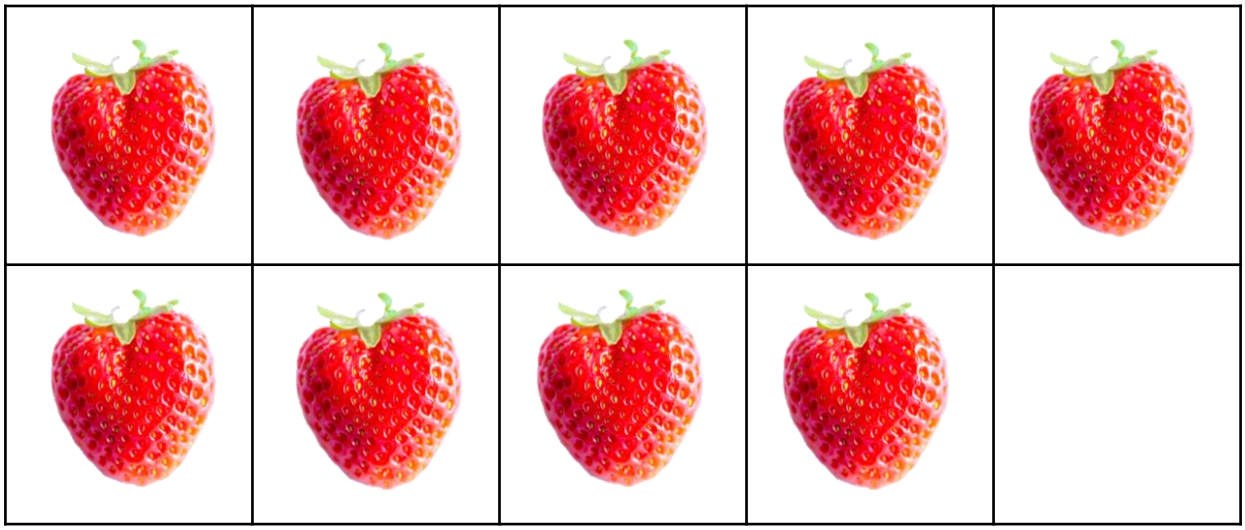

,

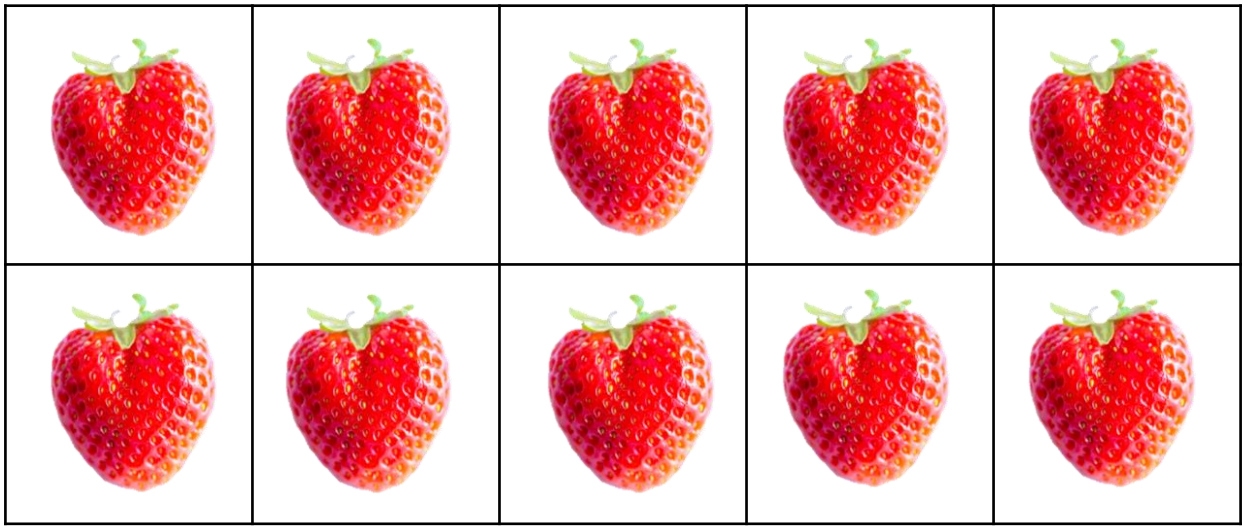

,

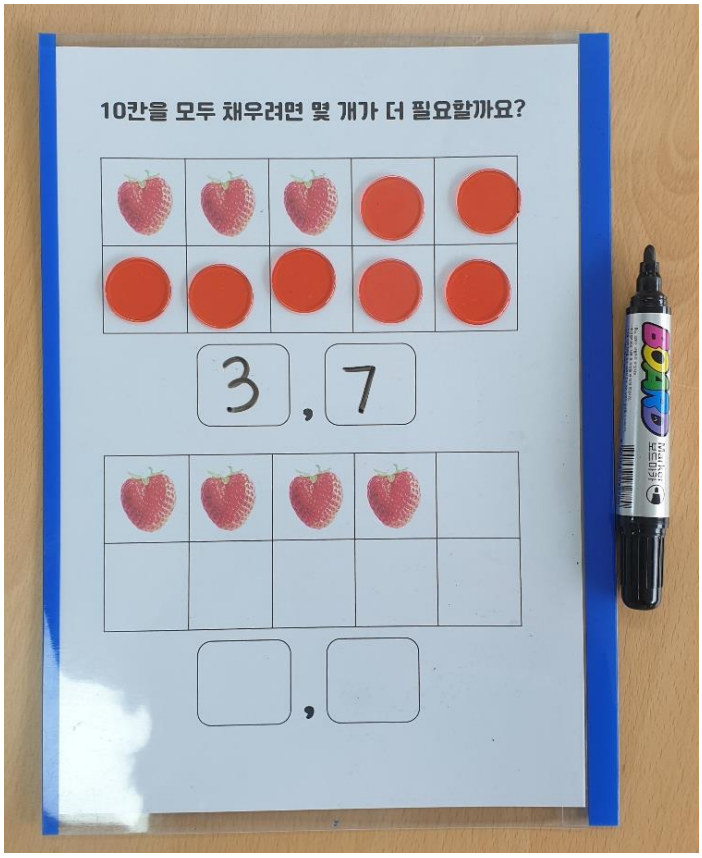
10칸을 모두 채우려면 몇 개가 더 필요할까요?
3 , 7

9	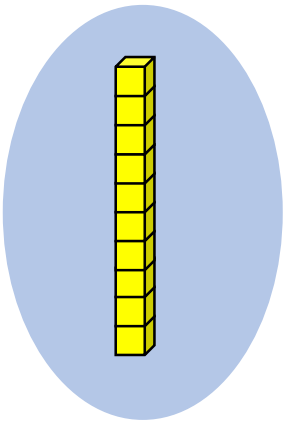	10	10		
10		8			10
9		10	10		
8	숫자를 찾아서 접어 보아요.	10	10		
10		9		@ Hands-on summer	10

8	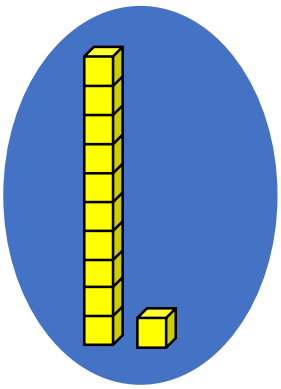	11	11		
11		8			11
9		11	11		11
6	숫자를 찾아서 접어 보아요.	8			
7		11	11	@ Hands-on summer	

12	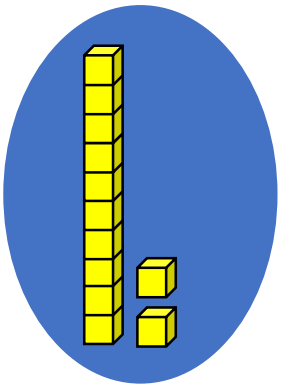 숫자를 찾아서 접어 보아요.	11		@ Hands-on summer	12
9		13			
11		12	12		
12		11			12
12		13			12

8	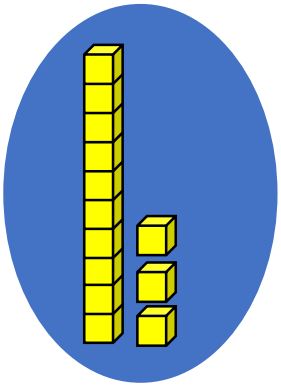 숫자를 찾아서 접어 보아요.	13	13	@ Hands-on summer	
11		12			
13		13	13		13
13		13	13		13
7					

12	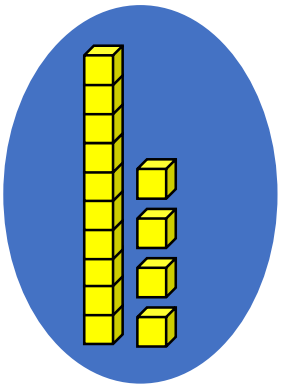 숫자를 찾아서 접어 보아요.	11		@ Hands-on summer	
14		13			14
11		14	14		
12		11			
14		14	14		14

8	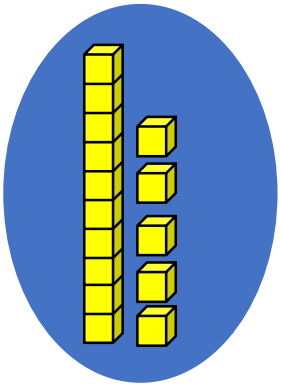 숫자를 찾아서 접어 보아요.	13		@ Hands-on summer	
15		12			15
13		15	15		
15		15	15		15
7					

접었다 폈다

수를 세어 숫자를 적어 넣어요.

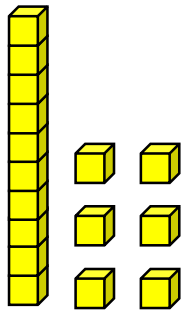

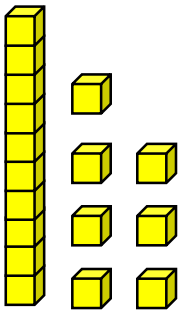

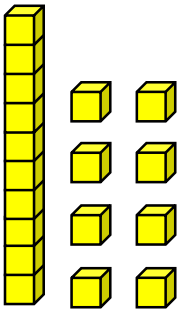

풀칠

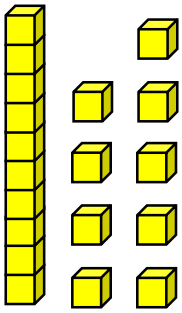

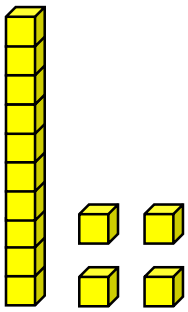

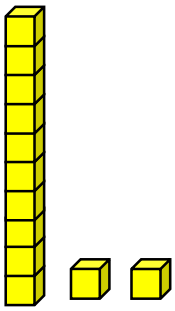

10(십)	1 (일)

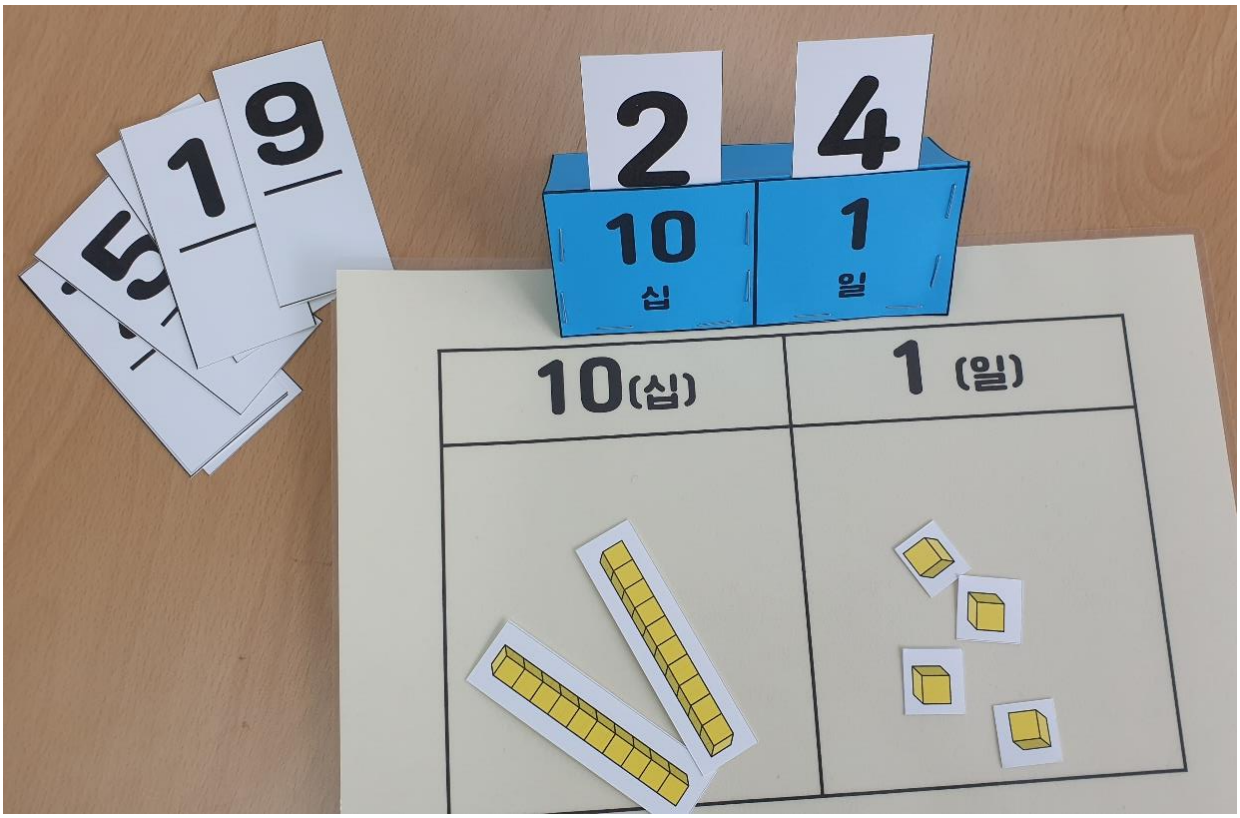

<3> 몇십 몇 알기

10	1
십	일

10	1
십	일

9
1
5
2
4
10
십
1
일

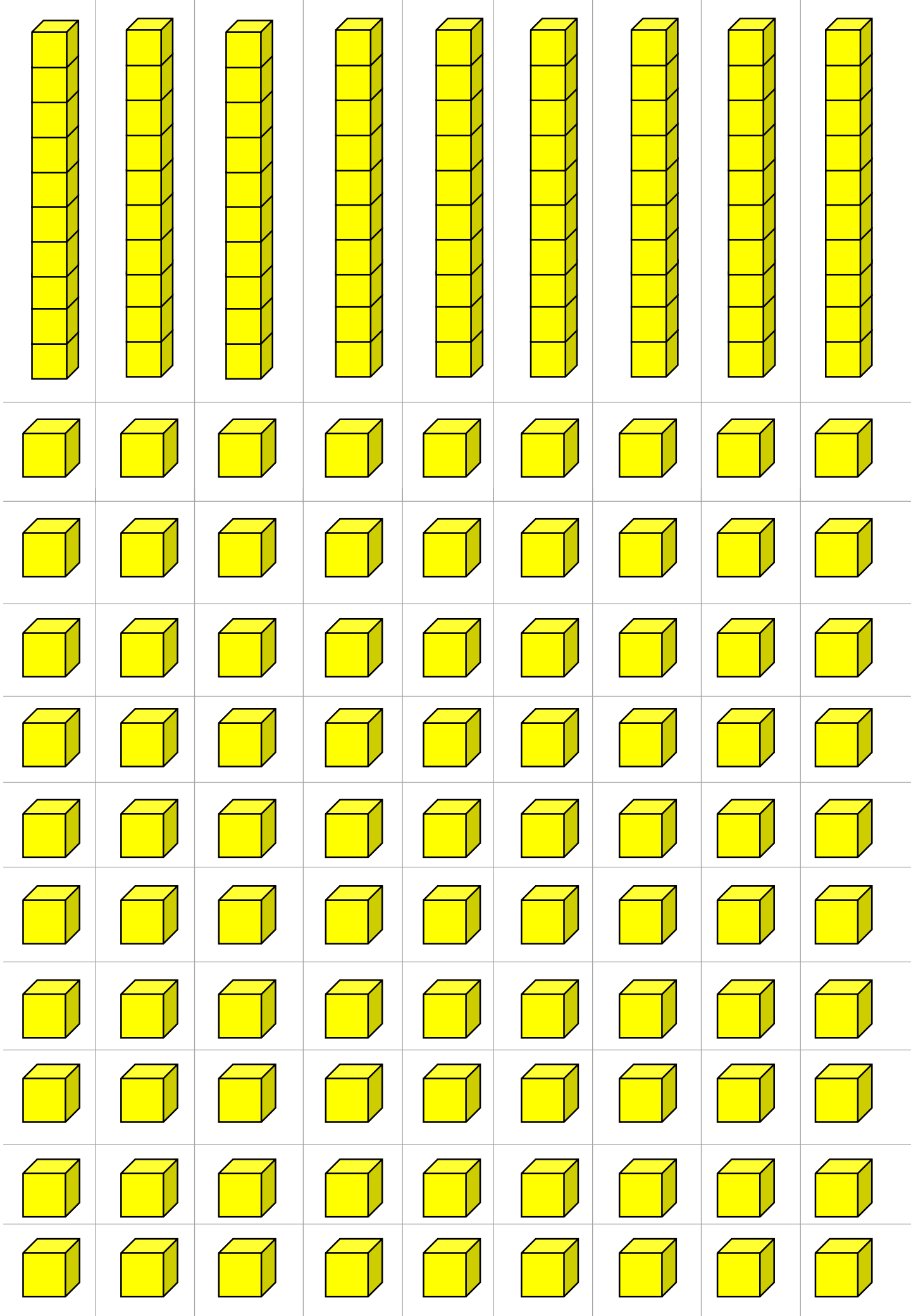

10(십)
1 (일)

0	1	2	3	4
5	6	7	8	9

50	10
	20
	30
	40

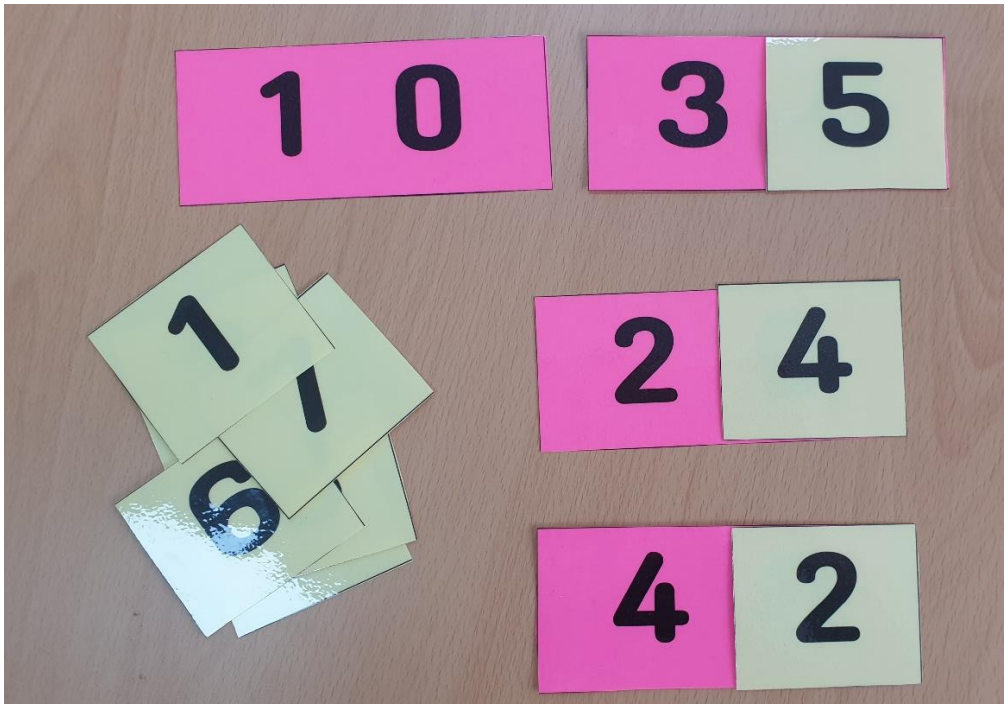

1	2	๑
3	4	
5	6	
7	8	

10
35
1
1
6
24
42